لجنة الطب والجراحة

# رَوح

# CVS

## Lab

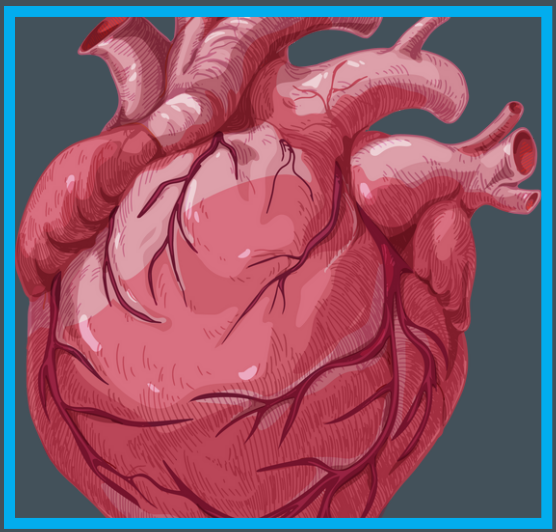

**1-**

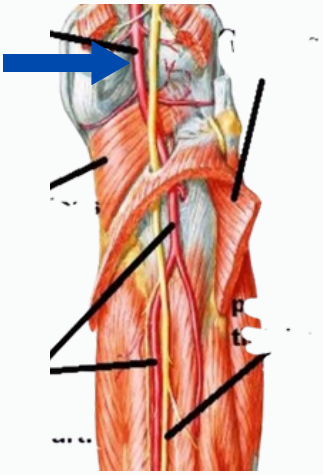

**What is the labelled structure**

**A- popletial artery**

**B- femoral artery**

**C- posterior tibial**

**Answer: a**

**2-**

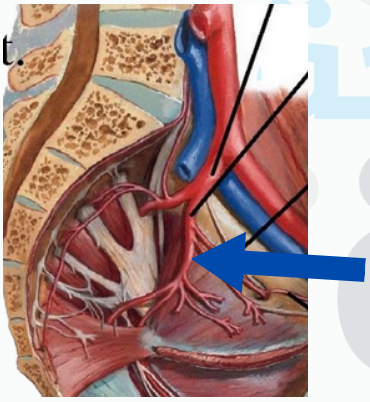

**What is the labelled structure**

**A- popletial artery**

**B- femoral artery**

**C- posterior tibial**

**Answer: a**

**3-**

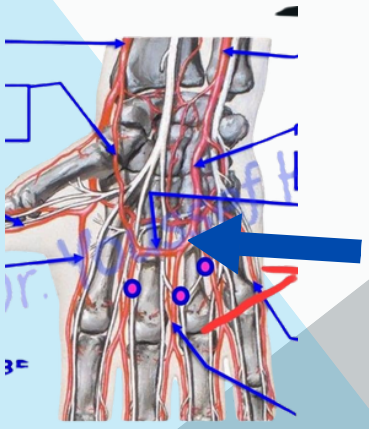

**What is the labelled structure**

**A.Superficial palmar arch**

**B.deep palmar arch**

**Answer: A**

**4-**

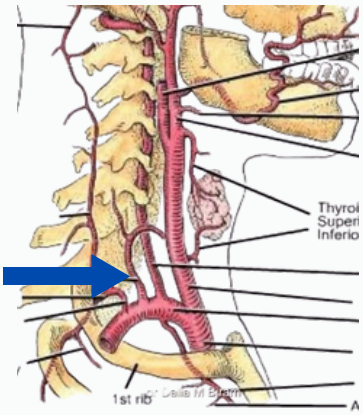

**What is the labelled structure**

**A. Inferior thyroid artery**

**b. Thyrocervical trunk**

**Answer: b**

**5-**

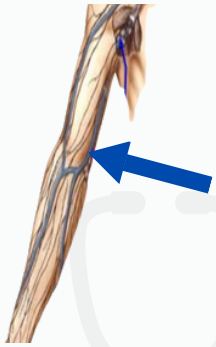

**What is the labelled structure**

**A. Cephalic**

**b. Median cupital**

**c. Basilic**

**Answer: c**

**6-**

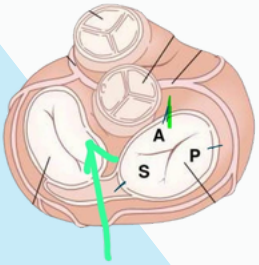

**What is the labelled structure**

**A. Anterior cusp of the mitral valve**

**b. Anterior cusp of the tricuspid valve**

**C. Posterior cusp of the mitral valve**

**Answer: A**

**7-**

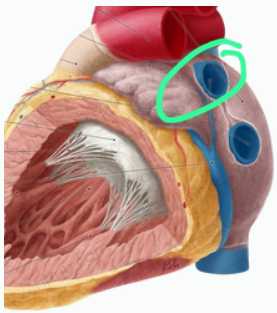

**What is the labelled structure**

**A. Right pulmonary vein**

**b. Right pulmonary artery**

**C. Left pulmonary vein**

**d. Left pulmonary artery**

**Answer: c**

**8-**

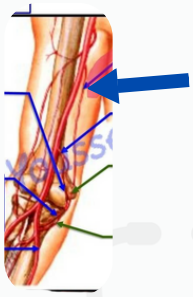

**What is the labelled structure**

**A.Superior ulnar collateral artery**

**B.Inferior ulnar collateral artery**

**C.Posterior branch of inferior ulnar collateral artery**

**D.Posterior ulnar recurrent artery**

**Answer: a**

**9-**

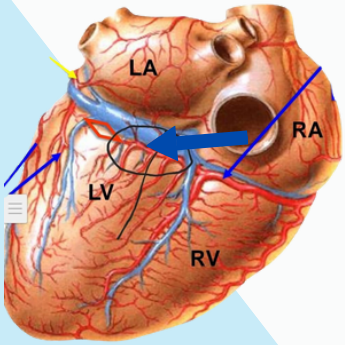

**What is the labelled structure**

**A.right coronary artery**

**B. left coronary artery**

**C.circumflex artery**

**Answer: a**

**10-**

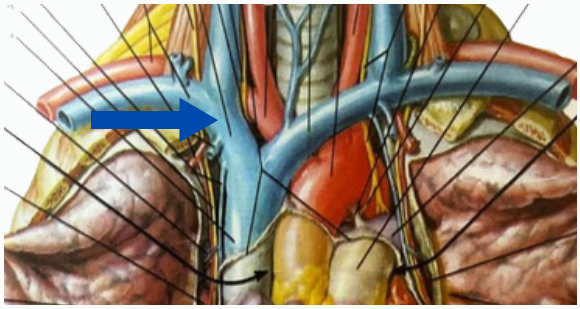

**What is the labelled structure**

A.subclavian vein

B. Internal thoracic vein

C.right brachiocephalic vein

**Answer: C**

**11-**

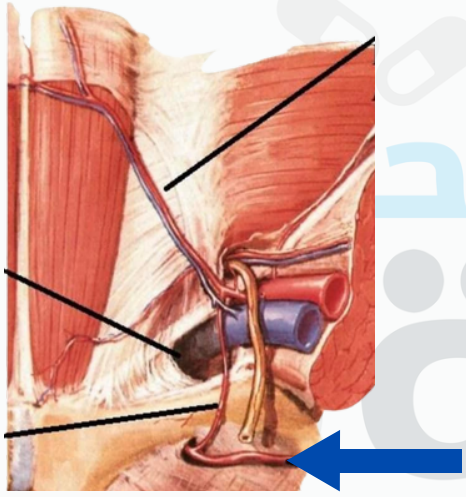

**What is the labelled structure**

A.obterator artery

B. Inferior epigastric artery

**Answer: a**

**12-**

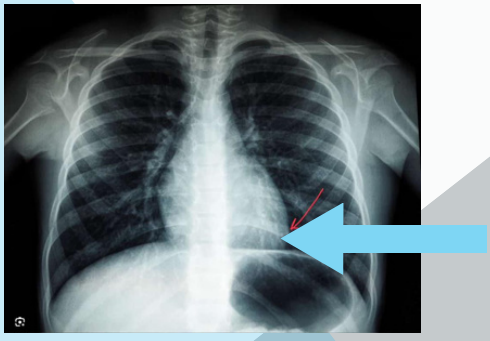

**What is the pointed structure**

Apex of the heart

# HISTO

**13-**

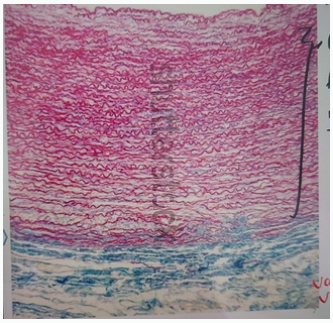

**choose the true statement regarding this pic**

**adventitia have vaso vasorum**

**14-**

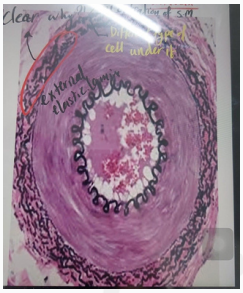

**this vessel is**

**A-radial artery**
**b- aortic artery**

**Answer: A**

**15-**

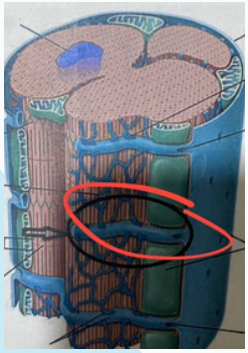

**choose the true statement regarding this pic**

**A- Diad at Z line**

**Incorrect**

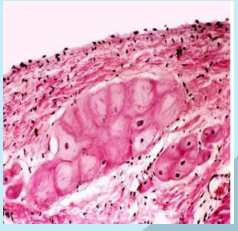

**1)contain glycogen**
**2)in group**
**3)low myofibrals**
**4) no T tubules**
**5)Smaller than cardiomyocytes**

**16-**

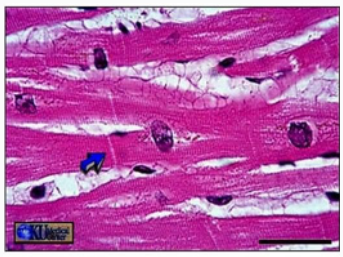

**choose the true statement regarding this pic**

**Has multiple large mitochondria**

# PATHO

**17-**

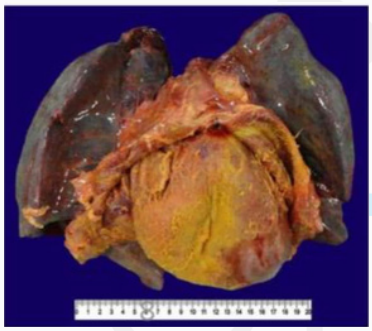

**choose the true statement regarding this pic**

**A.arthritis**

**B. Carditis**

**C.arrhythmia, murmurs**

**D.fever**

**C. Erythema Marginatum**

**D. Chorae**

**Answer: c**

**18-**

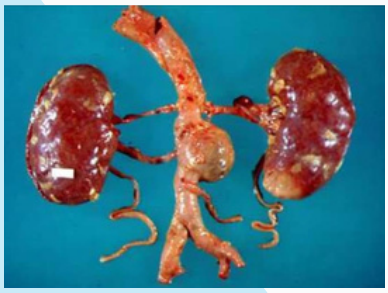

**one of the following not associated with hic condition**

**1)loss elastin**

**2)loss collagen**

**3)mutation in TP53**

**4)systemic hypertension**

**5)atherosclerosis**

**Answer: 3**

**19-**

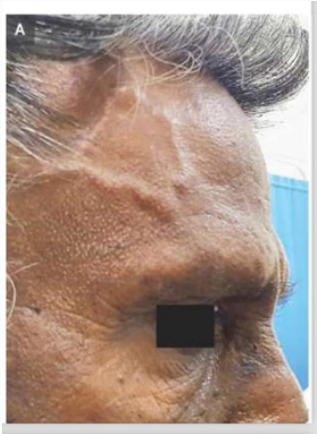

**stain using to diagnose?**

1)elastin stain
2)Masson
3)Gimsa

**Answer: A**

**20-**

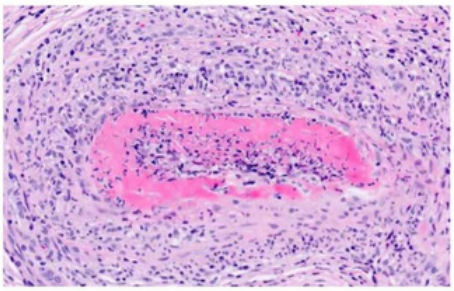

**Cause of this condition**

1)c-ANCA
2) immune complex deposition
3)granuloma formation
4)the most common paraneoplastic vasculitiss

**Answer: B**

**21-**

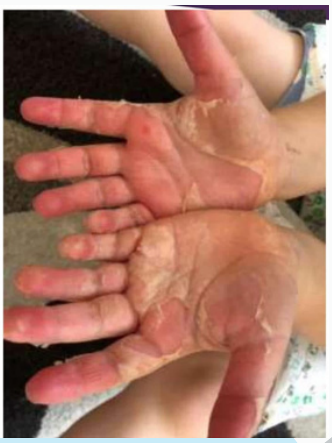

**Correct sentence about this picture**

1) proceeded in histology with colony of pathogens
2)anti endothelial cell antibodies
3)vascultits of child hood affect small to medium arteries
4)antibiotic can correct cardiac manfisation

**Answer: B**

**22-**

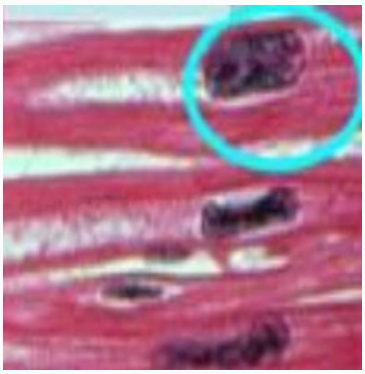

**choose the wrong answer**

1) left ventricular hypertrophy
2)atrial enlargement
3) right ventricular hypertrophy
4)hypertension
5)normal heart size

**Answer: 5**

**23-**

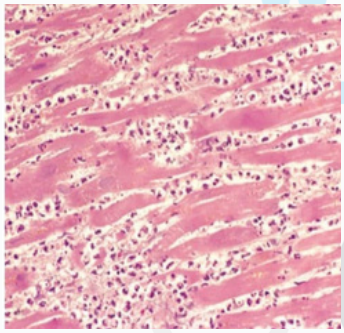

**Time for this biopsy (from the time of insult) ?**

1)1-3 days , post mortum
2)7-10 days , post mortum
3)10-14 days , post mortum
4) more than one month

**Answer: A**

**24-**

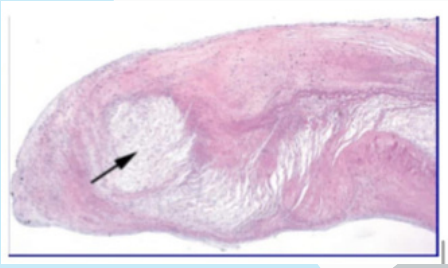

**correct**

1)abnormal collagen type V
2)deposition of glycosaminoglycan
3)thin fibrosa
4)associated with down syndrome

**Answer: 2**

الطب والجراحة

**25-**

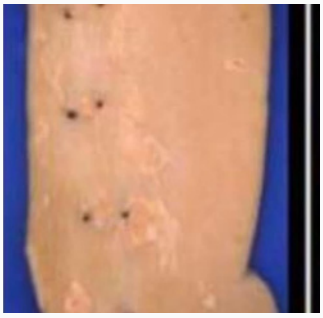

**What correct about this pathology that is the earliest part of atheromatous plaque formation?**

A.Dense histolytic infiltrate with dense core lipid

B.Thick Fibrous cap

c.fibrin and platelets

**Answer: A**

**26-**

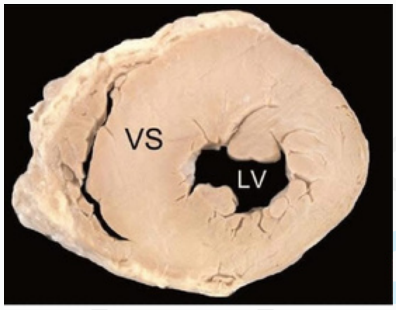

**The estimated ejection fraction is ?**

A.100%

B.80%

C.40%

D.20%

E.10%

**Answer: B**

# PHYSIO

**27- Correct about Person with a blood pressure of 130/73 ?**

Pulse pressure is 57*

**28-Position of sphygmomanometer**

1) at level of the heart, brachial artery

2) at level of the heart , Radial artery

3) at level of the heart, femoral artery

**29-What is the cause of Korotkoff sounds?**

1)produce due to contraction of heart

2)produce due to turbulence of blood

3)closure of A-V valve

4)closure semilunar valve

**Answer: 2**

**30- Correct about measurement of arterial pressure?**

1) sphygmomanometer less accurate than palpatory
2) Korotkoff sounds due to laminar flow
3)low sound give me the diastolic pressure
4)systolic pressure due to first sound
5)more inflated some time , give me false low pressure

**Answer: 4**

**31- About R wave , correct sentence?**

1) ventricular systole
2)duration =0.04
3) ventricular repolarization

**Answer:**

**32-Correct about PR interval?**

1) two waves
2)end of p wave to beginning of QRS
3) duration from 0.12 – 0.20 second
4)prolonged in tachycardia
5)It is a straight line

**Answer: 3**

**33-About ECG , one is correct?**

1)aVL is unipolar
2)lead two records the potential difference between left leg and left arm
3) V2 between V1 and V3
4)V6 mid axillary line
5) Lead 1 measures the potential at righ arm

**Answer: A**

**34.Incorrect about p wave ?**

A.It amblitude is 1 m.v
B.Its duration is 0.1sec
C.Inverted in nodal ryhtm
D.Atrial depolarization
E.Positive wave

**Answer: A**