REACTIONS OF THE FUNCTIONAL GROUPS I ALKANES, ALKENES, AND AROMATICS

Name : ..... Section : .....

1. write the chemical structure for the following Organic Compound:

   a) n-Pentane 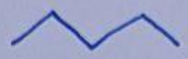

   b) 2-Pentene 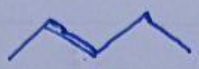

   c) Anthracene 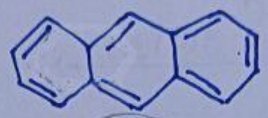

   d) p-Chlorotoluene 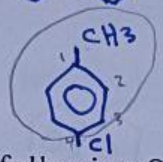

1, 4 -

2. Write an example for each following Organic Functional Group:

   a) R-C(=O)-R Ketone CH_3COCH_3

   b) R-C(=O)-H Aldehyde $CH_3CH_2CH_2CHO$

   c) R-NH Amine $CH_3CH_2NH_2$

   d) R-OH Alcohol CH_3CH_2OH

   e) R-C(=O)-O-R Ester $CH_3CH_2CH_2COOCH_3$

   f) R-C(=O)-OH Carboxylic acid CH_3COOH

3. Write the resonance structure for Benzene.

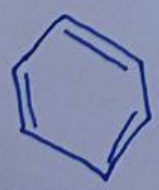

or

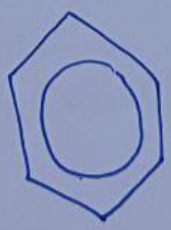

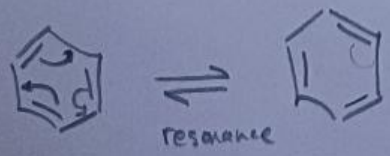

more stable